Op Amps II

Op-amp relaxation oscillator

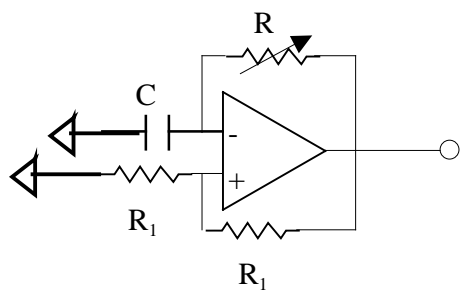

Figure 1: Relaxation Oscillator.

Build the relaxation oscillator shown in Figure 1 above. The output should be a square wave with a frequency about 1/(2RC). Resistor R_1 can be any value between 1K and 1 M. Resistor R is one side of a potentiometer. Examine the voltages at (+) and (-) inputs and at the output and follow the action of the switching. It is useful to display v_+ and v_- simultaneously on the same scale to illustrate that the switching occurs at the crossover of v_+ and v_-.

Low-pass resonant filter

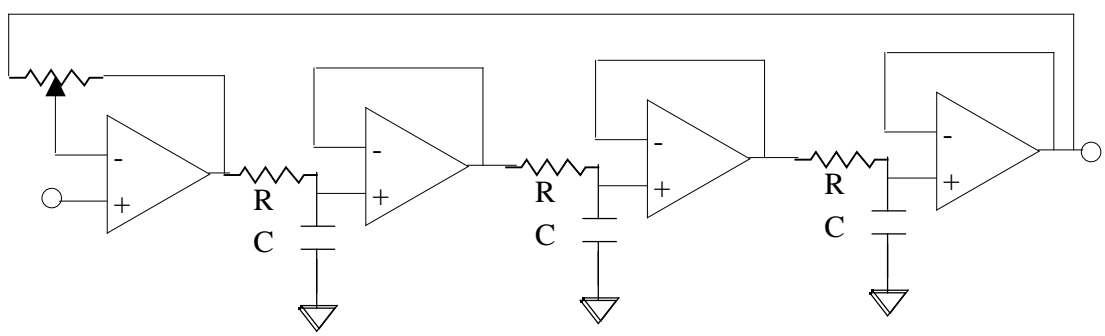

Figure 2: Low pass resonant filter.

Show that the transfer function for the low pass resonant filter, shown in Figure 2, is given by:

$$H(\omega) = \frac{1}{(1-x) + x(1 + j\omega\tau)}$$

where = RC and x is the ratio of R_1 to the total pot resistance $R_1 + R_2$.

[Hint: Begin by naming the output voltages of each op amp, from left to right, as v_1 through v_4. Then use the infinite gain assumption to show that:

$$\frac{(v_4 - v_{in})}{R_1} = \frac{(v_{in} - v_1)}{R_2}$$

Next, use what you know about RC filters to find v_4 in terms of v_1.]

When you understand the equation for the transfer function, build the circuit. It is convenient to use a TL084 with four op amps in a package (pinout in Fig. 4 below).

Choose *RC* so that the resonant frequency is 2 to 5 kHz. Tune the pot until the circuit nearly oscillates. See how close you can get. Notice how oscillations grow and die exponentially. Find the resonant frequency by feeding in a sine signal from a function generator. (You may need to decrease the input voltage considerably to avoid saturating the filter near resonance.) Check the high frequency roll off. It should be proportional to 1/ ^{3}. Estimate the gain at resonance. Observe how the phase shift changes at resonance. Observe that the phase shift is not zero at the frequency where the gain is maximum. Make a Bode plot of the transfer function. (Spend your time wisely here by starting with a survey to find the frequencies where important features occur. Important features include resonance, high-frequency roll off and low-frequency constant region.)

State-Variable Filter

Alternatively, build the state-variable filter shown below in Figure 3.

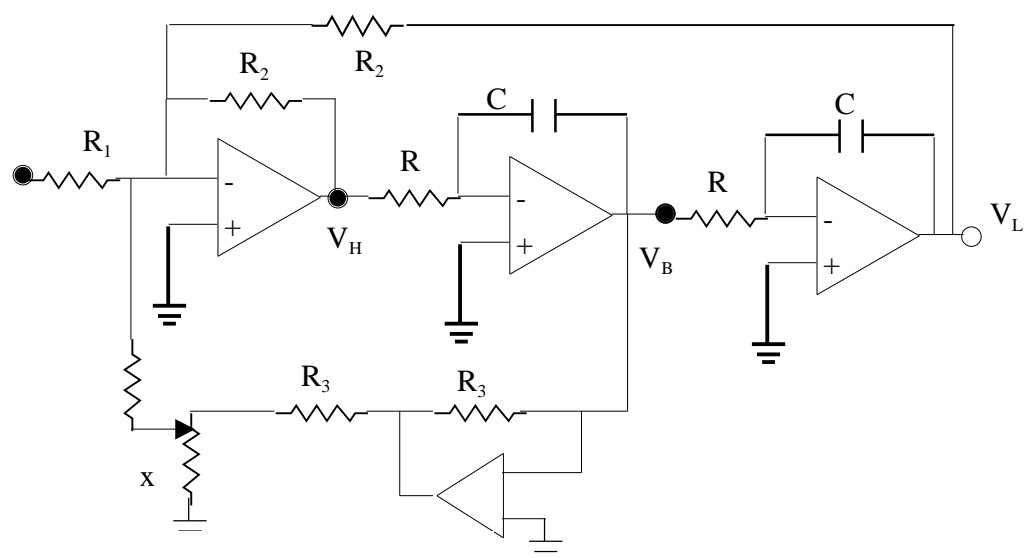

Figure 3: State-Variable Filter.

The state-variable filter has low-pass, band-pass, and high-pass outputs. The resonance frequency can be controlled with the time constant = RC, and the Q can be controlled independently.

Show that the gain of the high-pass output is given by

$$H(\omega) = \frac{g\omega^2}{\omega_0^2 - \omega^2 + j\omega\omega_0 x}$$

Where $g = R_2/R_1$ and $_0 = 1/ = 1/RC$.

The resonance frequency can be tuned if R is a dual pot. The height of the resonance peak (Q) is controlled by x.

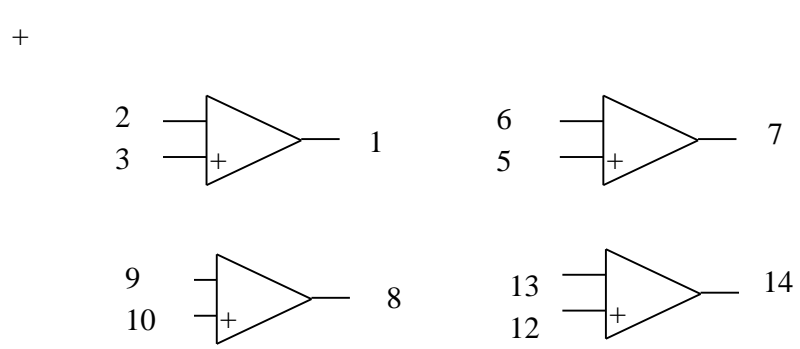

$+V_{CC}$ at pin 4 and $-V_{CC}$ at 11.

Figure 4: Pinout of TL084 four op amp package.