Diodes

V-I Characteristics – signal diode

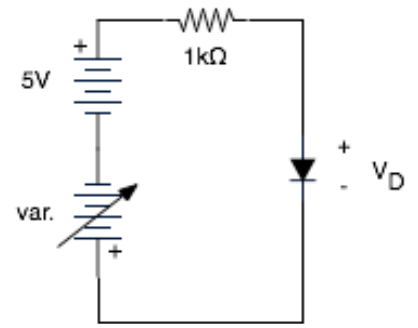

Figure 1: Diode Measuring Circuit

Measure the voltage-current characteristic of a standard signal diode, the 1N914, using the circuit shown in Figure 1 below. The purpose of the back-to-back power supplies is to make it easy to make measurements near zero supply voltage. Plot the V-I

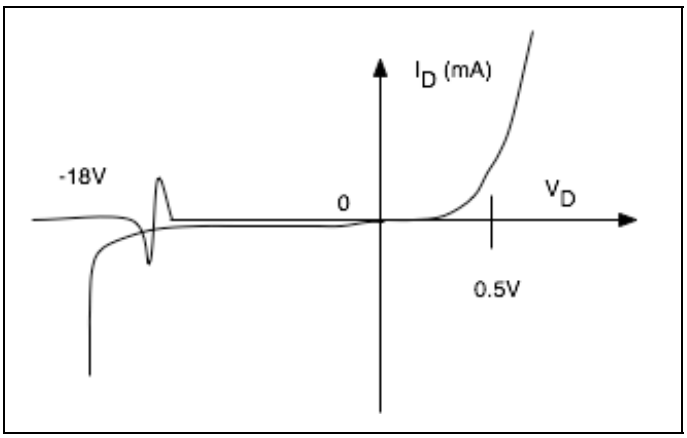

Figure 2: Diode Characteristic Curve

characteristic to show the rapid rise in forward current when the forward voltage approaches 0.7 volts. It should look something like the curve in Figure 2.

Notice that the current in milliamps is given by the voltage across a 1kΩ resistor as measured in volts. Therefore, you can measure I vs. V by connecting a digital voltmeter alternately across the resistor and the diode. In a moment you will use a LabView

program to repeat this measurement I vs. V.

Temperature dependence

Reverse bias the diode with ~-20 V and observe the reverse current (should be about 0.2 μA). Touch a hot soldering iron to the metal lead close to the diode and note the percentage change in reverse current. There is a big effect because the minority carriers that transport the reverse current are thermally generated. Now bias the diode in a forward direction to get a forward current of about 0.2 mA. Repeat the heat treatment and observe the change in current.

V-I characteristics of diodes using LabView

Repeat the measurement I vs. V for a standard signal diode using the LabView program, I_vs_v using a 1kΩ resistor for the standard. Make a printout of the curve and insert into your lab notebook.

Use LabView to measure the V-I characteristic for a Zener diode, the 1N4734, which has a Zener voltage of 5.6 V. (Note: In the forward condition, current flows out of the terminal labeled with the band.) Plot the V-I characteristic using the LabView program and note the dramatic increase in reverse current when the voltage reaches 5.6 volts. A Zener diode, biased at this breakdown condition, is a stable voltage reference because the voltage does not change much even though the current may change. Make a printout of the curve and insert it into your lab notebook.

The Half-Wave Rectifier

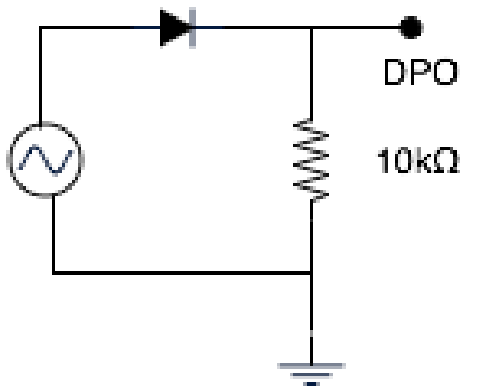

Figure 3: Half-wave Rectifier.

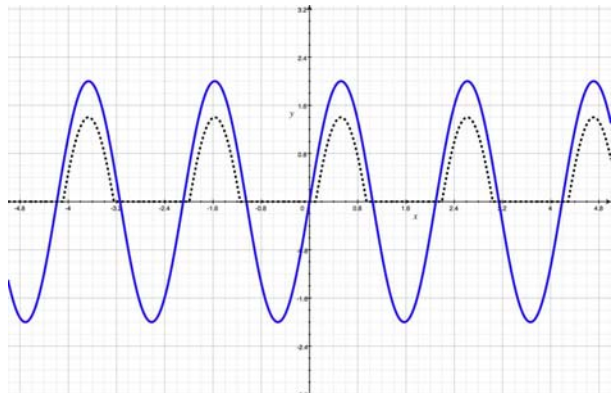

Figure 4: V_{in} (solid) and V_{out} (dashed)

The basic half-wave rectifier with resistive load looks like the circuit in Figure 3. The Input and Output waveforms are shown Figure 4.

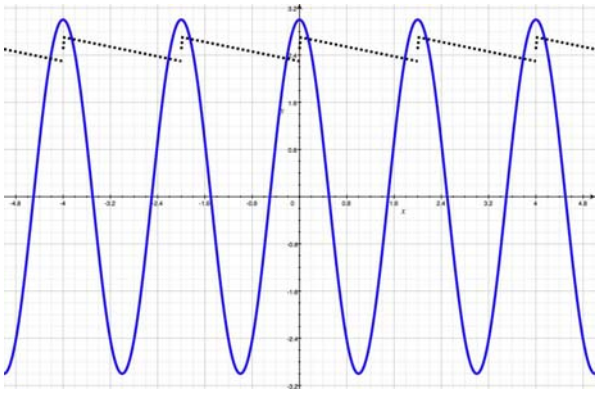

Figure 5: Input (solid) & output (dashed) waveforms

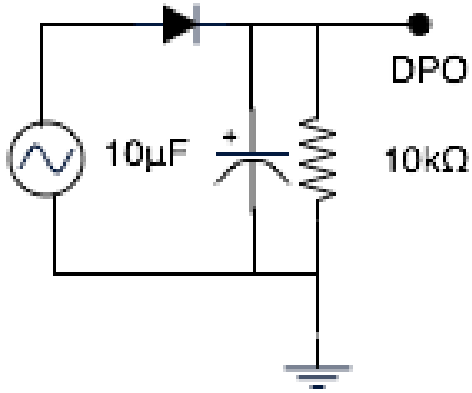

Figure 6: Half-wave rectifier with capacitor.

The half-wave rectifier with filter capacitor and resistive load is shown in Figure 6 with the input and output waveforms in Figure 5.

The capacitor is electrolytic. You must obey the polarity markings when you connect this capacitor in the circuit.

Use a 10 V peak to peak 60-Hz signal as the source.

(a) Begin with the capacitor disconnected. Observe the half-wave rectified pattern on the oscilloscope. Verify that the frequency of the pattern is 60 Hz.

(b) Add the 10-µF capacitor, getting the polarity right, but remove the load resistor. Observe how the capacitor integrates the rectified power to make a smooth DC source. We might imagine using such a source to power some electronics that need a stable source.

(c) Add the resistive load back into the circuit and see how the load causes the output of the power supply to "ripple". You may need to AC couple the scope and increase the gain to see the ripple well. Verify that the frequency of the ripple is 60 Hz. Use the "measure" utility of the scope to examine the phase of the ripple with respect to the phase of the input AC voltage. Over what phase range of the AC input signal does the capacitor charge?

The Full-Wave Rectifier

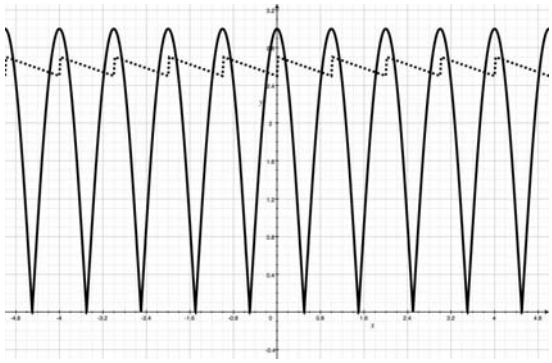

Figure 8: V_{in} (solid); V_{out} (dash)

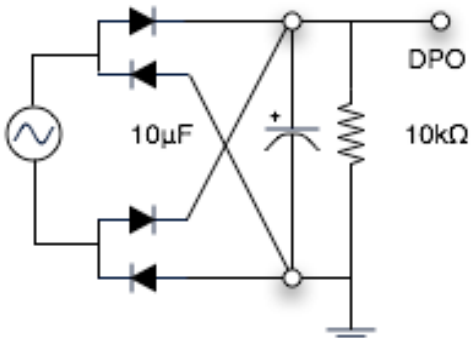

Figure 7: Full Wave Rectifier.

The full-wave rectifier, with filter capacitor and resistive load, is shown in Figure 8 with the input and output waveforms in Figure 7.

Build the circuit above. Use a 10 V peak to peak, 60-Hz signal.

(a) Begin with the capacitor disconnected. Observe the full-wave rectified pattern on the oscilloscope. Verify that the frequency of the pattern is 120 Hz. [Note: Because the two channels of your oscilloscope have a common ground, it is not possible to view both the input and the output of the rectifier at once.]
(b) Add the 10-µF capacitor, getting the polarity right, but remove the load resistor. Observe how the capacitor integrates the rectified power to make a smooth DC source.
(c) Add the resistive load back into the circuit and see how the load causes the output of the power supply to "ripple." Verify that the frequency of the ripple is 120 Hz.
(d) Reduce the resistive load by making the resistor 47kΩ instead of 10kΩ. Observe that the ripple decreases. Once again you may need to AC couple and increase the magnification of the DPO.

Explain the advantage of the full-wave over the half-wave rectifier in making a stable power supply. In fact, neither supply is very good. Both are unregulated. Regulated power supplies will be studied in a later lab.

The PIN Diode

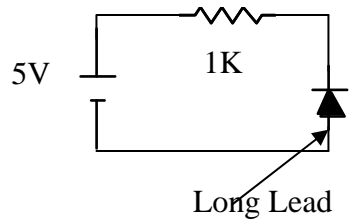

Figure 9: PIN Diode Circuit.

The PIN diode has intrinsic (not doped) material (I) in the junction between P and N type material. It makes a fast photo diode, wherein minority carriers are generated by photons. Because the photoeffect depends upon minority carriers, the diode is biased in the reversed condition for normal operation as a light-sensitive device. Use the PN323D pin diode in the circuit below to show a large increase in diode current when a bright lamp is brought close to the diode. What is the effect of elevated temperature on the reverse current? Reverse the diode to attempt to find the effect of light on the diode current in the forward-biased condition.

The Seven-Segment Display

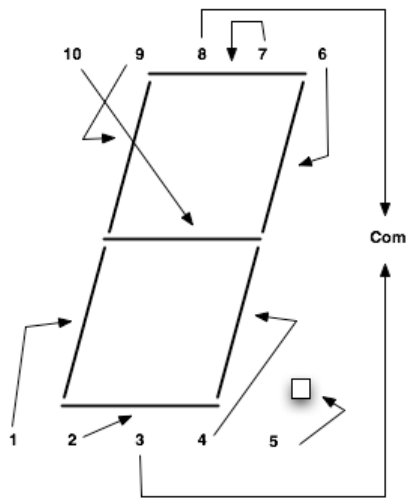

Figure 10: LN516RK Pinout.

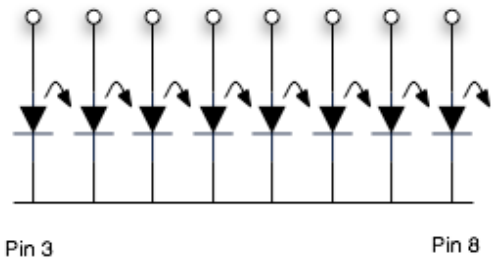

Figure 11: Common Cathode LN516RK.

The Seven-segment display uses 8 light-emitting diodes, including one for the decimal point. The LN516RK is a common cathode device, as shown in Fig11. The anodes are connected as shown in Fig. 10.

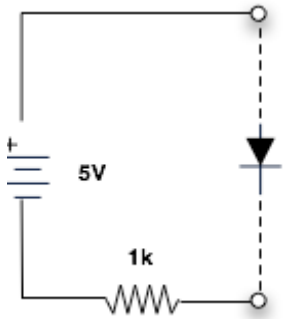

Figure 12: Measurement Circuit

Use the circuit in Fig. 12 to turn on segments and verify the diagram in Fig. 10.