Voltage, Current, Resistance and Ohm's Law

Goals of Experiment:

To gain familiarity with the ideas of voltage, current and resistance and to become familiar with the tools and equipment used in simple electrical measurements.

Necessary Equipment

1. Resistors of various magnitudes
2. Digital Multimeter (DMM)
3. Protoboard
4. Voltage Supply
5. Potentiometer

Procedure

1. Use a DMM to read the voltage of a power supply. *Note: If you blow a fuse in the DMM, on this occasion or another, you should replace the fuse inside on your own.*
2.

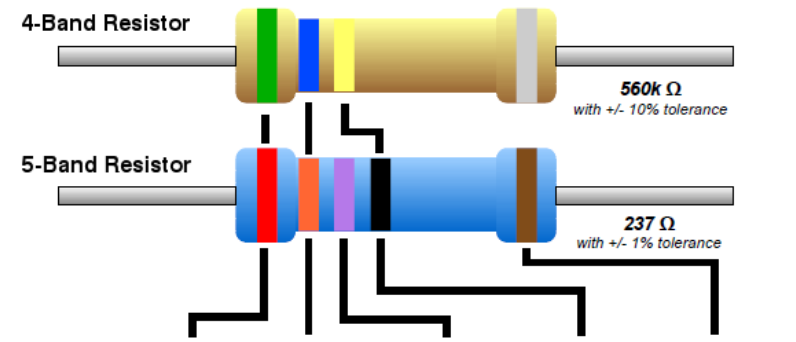

Use the resistor color code to find a 33 kΩ and a 1 kΩ miniature axial lead resistors. Check these values with a DMM. Are the DMM readings consistent with the tolerance rating marked on the resistor?

Color	A	B	C	Multiplier	Tolerance
Black	0	0	0	x 1 Ω	
Brown	1	1	1	x 10 Ω	+/- 1%
Red	2	2	2	x 100 Ω	+/- 2%
Orange	3	3	3	x 1K Ω	
Yellow	4	4	4	x 10K Ω	
Green	5	5	5	x 100K Ω	+/- .5%
Blue	6	6	6	x 1M Ω	+/- .25%
Violet	7	7	7	x 10M Ω	+/- .1%
Grey	8	8	8		+/- .05%
White	9	9	9		
Gold				x .1 Ω	+/- 5%
Silver				x .01 Ω	+/- 10%

Note: Every time you pick a component, such as a resistor, from a component bin, you should verify whether the value markings on that component agree with your

expectation. Unfortunately, it is common for the components to be returned to incorrect bins.

3. The power rating of a resistor depends on its size. Using the vernier calipers measure the length and diameter of one of your resistors. Compare your measurements with the data on the page from a component catalog at http://www.pa.msu.edu/courses/2013spring/PHY440/docs/DigiRes.pdf. What are the power ratings for your resistors?
4. Fit the DMM with alligator clips and wire leads to make a continuity checker. Use it to discover the pattern of electrical connections on a *protoboard*. Which holes are connected? You will rely on that pattern of connections in putting together circuits during laboratory exercises.
5. Use a DMM to measure the resistance of a 1 MΩ resistor, while holding one resistor lead in the fingers of your left hand and the other resistor lead in the fingers of your right hand. Repeat the measurement in a way that gets your body out of the circuit. Do you find a difference? Would you expect to find a difference if the resistance to be measured was 10 kΩ? Try it.
6. Predict and measure the combined resistance of:
   A) 82 kΩ and 100 kΩ in series.
   B) 82 kΩ and 100 kΩ in parallel.
7.

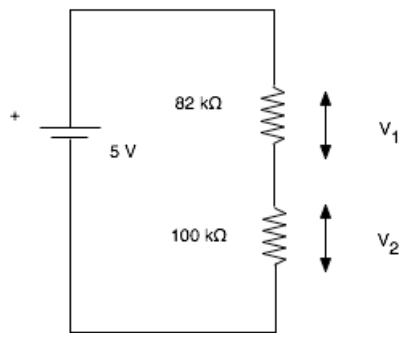

Figure 1: Resistors in Series.

The circuit in Figure 1 is known as a voltage divider. You can build it on your protoboard.
   A) Predict and measure the voltages V_1 and V_2. Compare with the supply voltage.
   B) Predict the battery current. Use the DMM to measure it.
   C) Suppose the 82 kΩ resistor is shorted. Predict the battery current and the current through the 100 kΩ resistor. Use the DMM to measure these.

8.

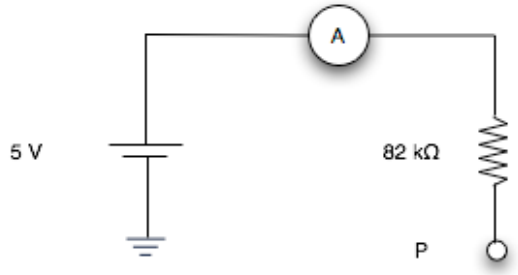

Figure 2: Open Circuit.

Figure 2 shows an open circuit. What is the current through the ammeter? What is the voltage at point P?

9.

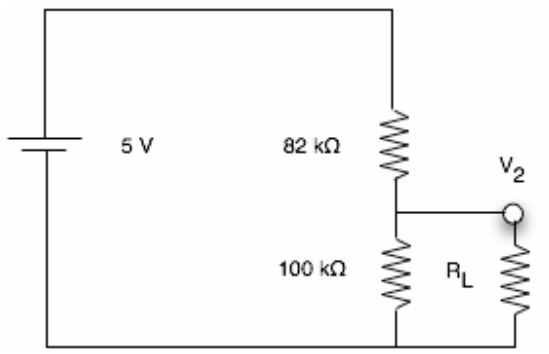

Figure 3: Voltage Divider.

Figure 3 shows a voltage divider that is loaded by a load resistor R_L. Predict how the voltage V_2 changes if $R_L = 1\ M\Omega$. Measure it. Predict how the voltage V_2 changes if $R_L = 330\ k\Omega$ and measure it.

10. A potentiometer (pot) has three terminals. Use a DMM to identify the terminal for the moveable tap on a standard rotary trimmer pot. Which terminals get connected together for maximum clockwise rotation? For maximum CCW rotation?
11. Adjust the pot so that the resistances of the two sides are equal. Show by measurements that this pot is now a voltage divider that divides the voltage by two. Does it matter what the net resistance of the pot is? How does the net pot resistance affect the behavior of this divider under loading?